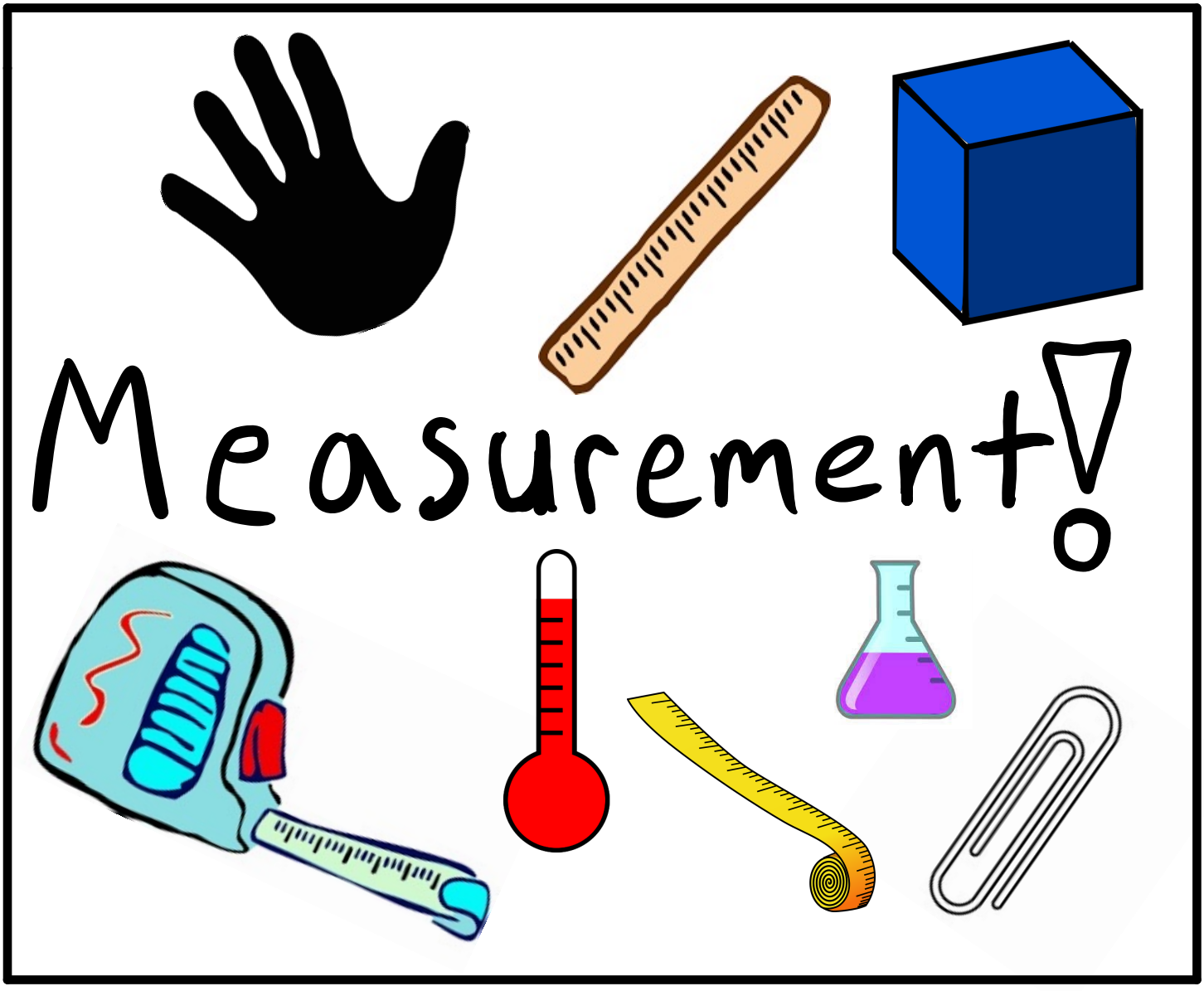
Measurement!

Length vs. Width

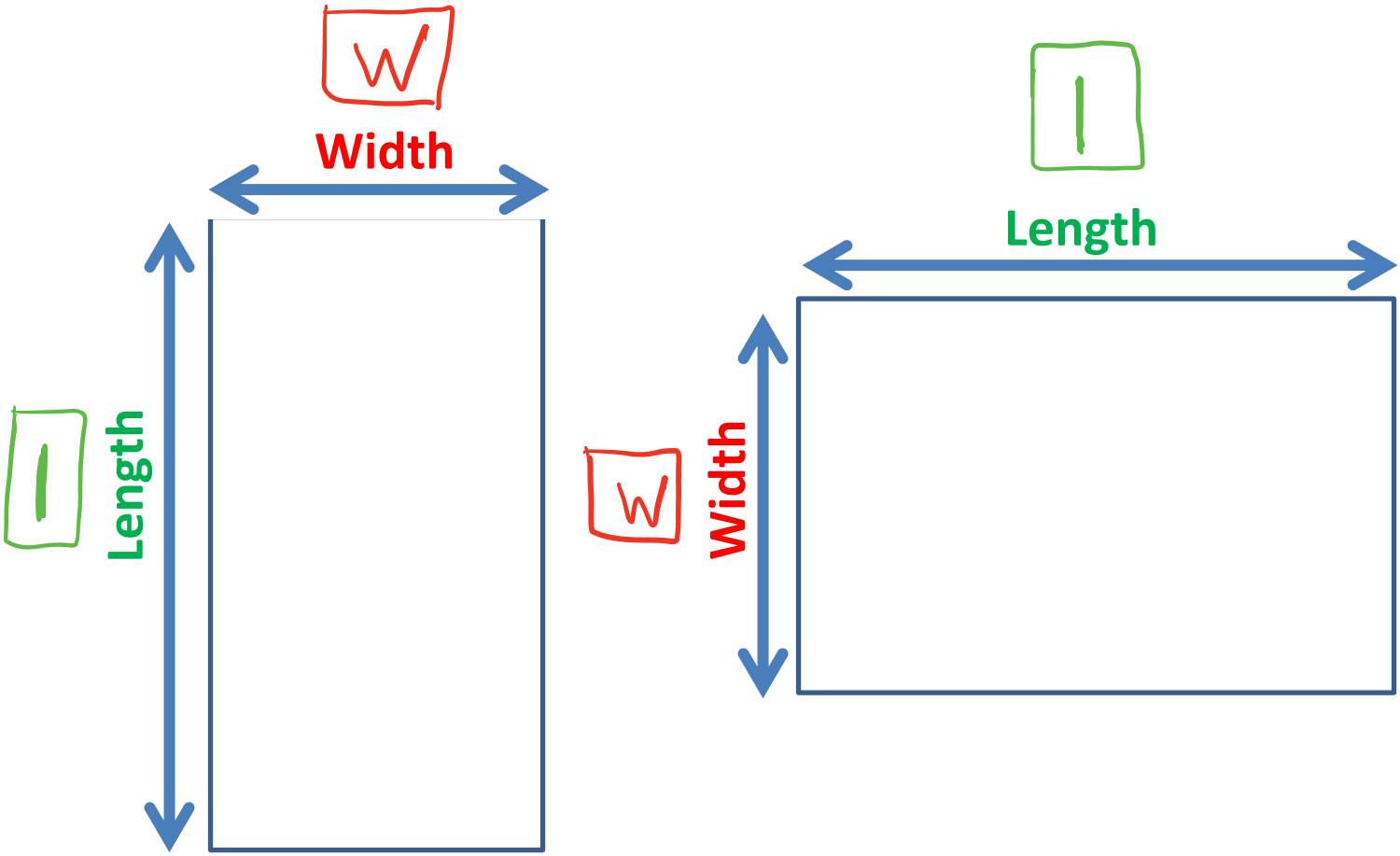

Width = shortest side of a shape

Length = longest side of a shape

Length vs. Width Practice

Width = shortest side of a shape

Length = longest side of a shape

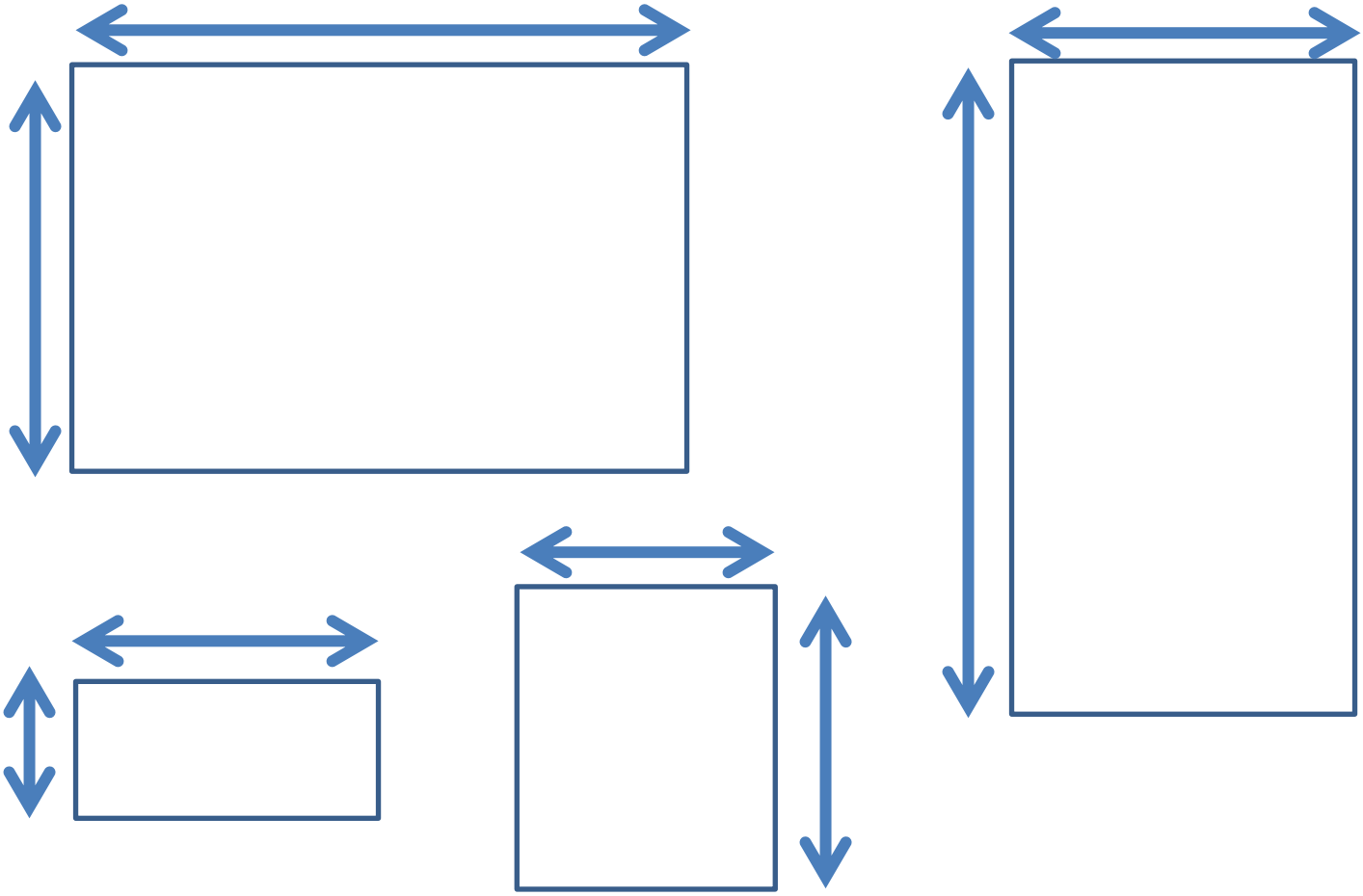

Directions: Write length or width next to each arrow.

l w

Let's estimate our measurements!

Estimate:

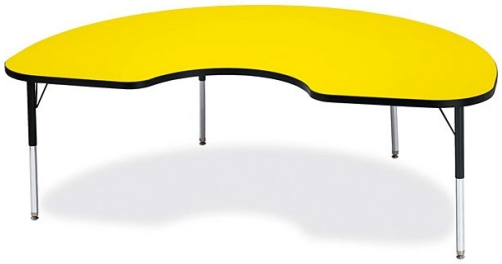

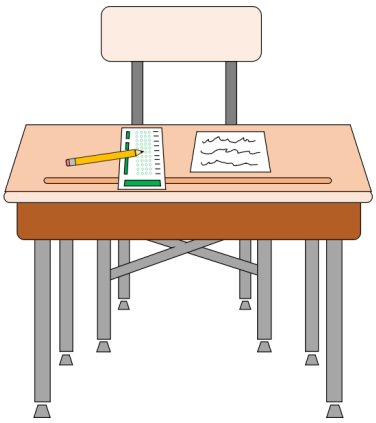

How many.....

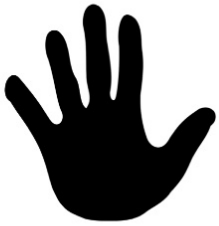

Long?_____ Wide?_____

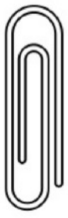

Long?_____ Wide?_____

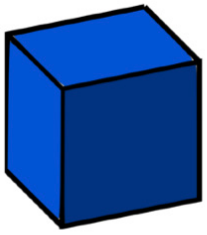

Long?_____ Wide?_____

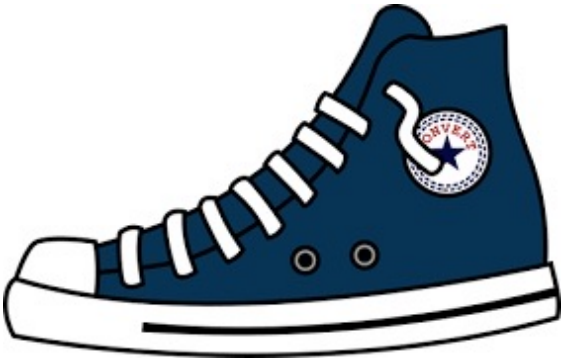

How many.....

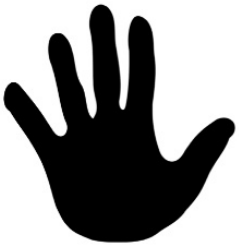

Long?_____ Wide?_____

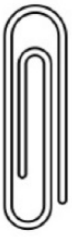

Long?_____ Wide?_____

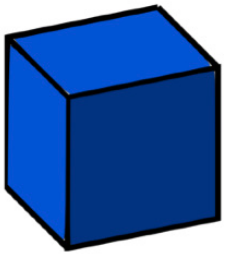

Long?_____ Wide?_____

Let's Measure!

How to measure:

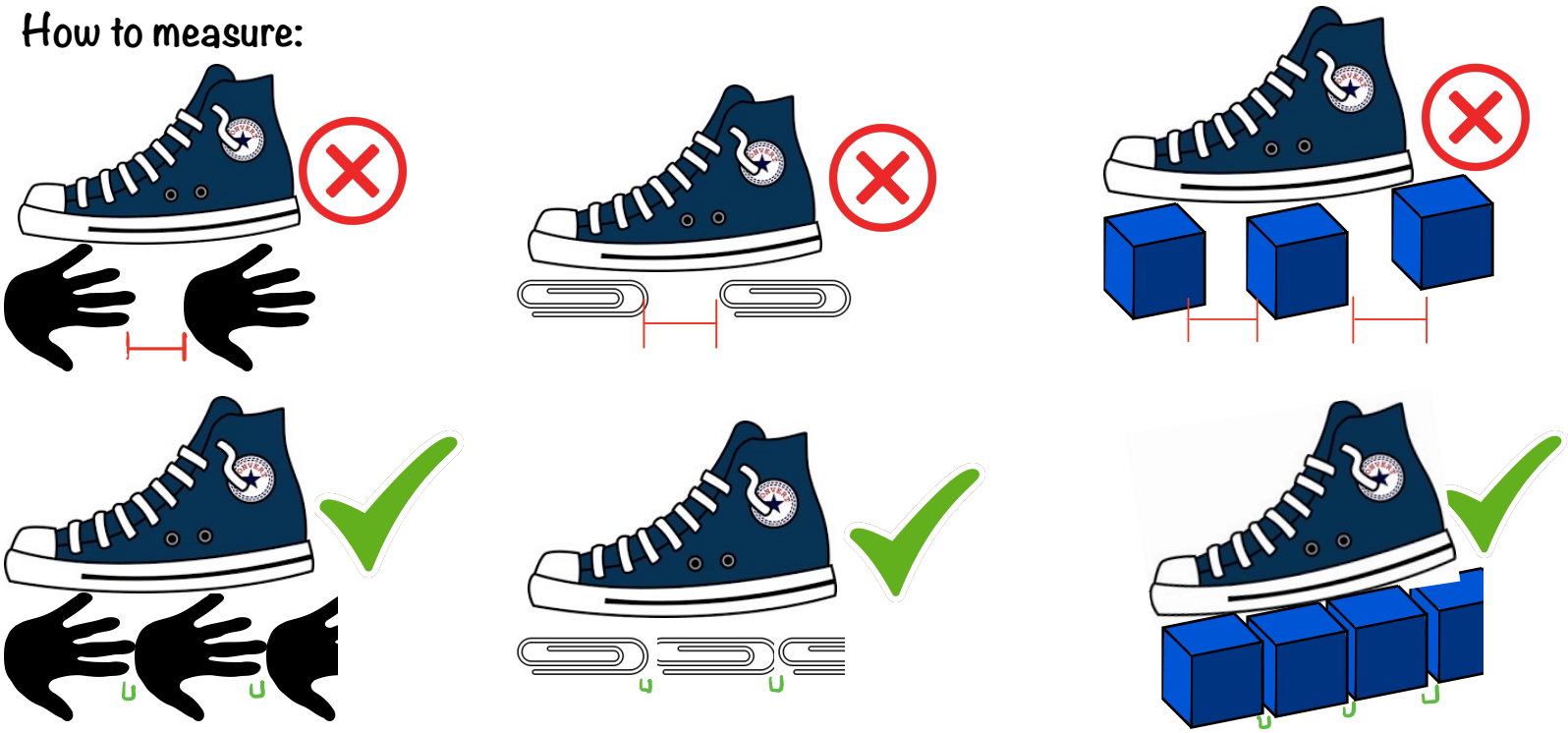

Measure your shoe!

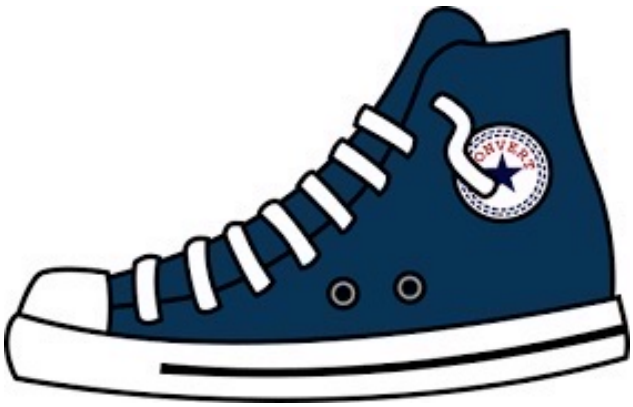

How many.....

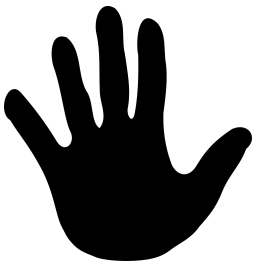

Long?_____ Wide?_____

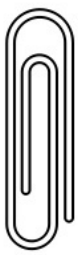

Long?_____ Wide?_____

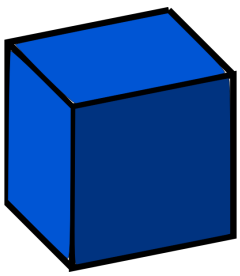

Long?_____ Wide?_____

Measure your desk or table!

Circle the table or the desk you measured below:

Use the guidelines to measure the table!

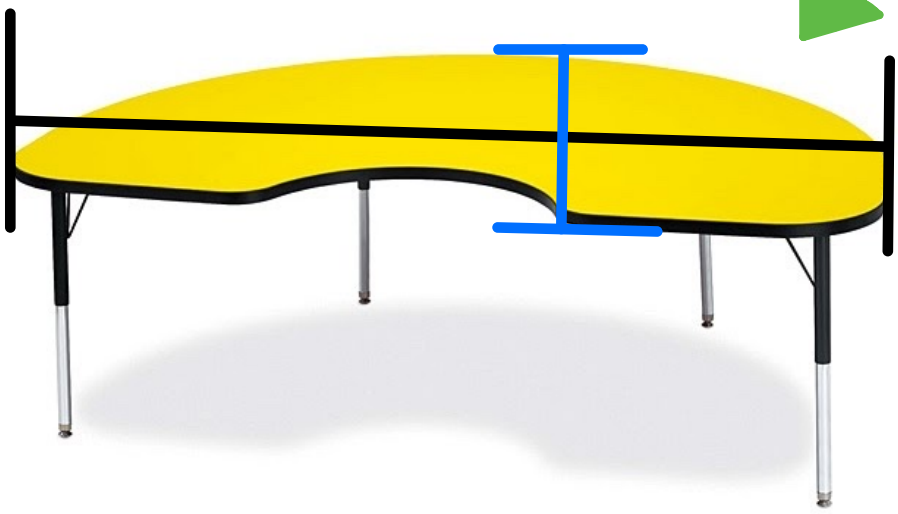

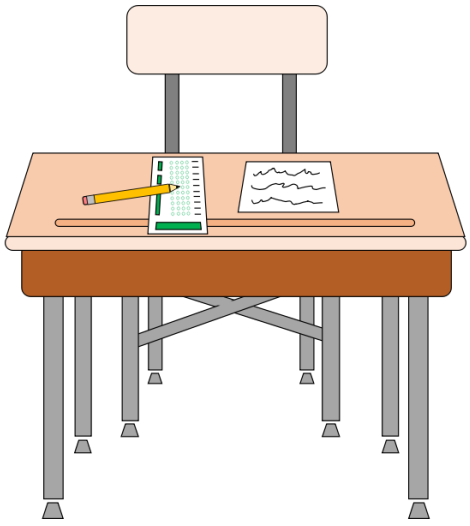

How many.....

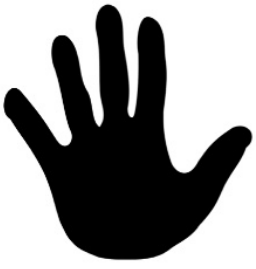

Long?_____ Wide?_____

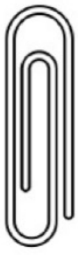

Long?_____ Wide?_____

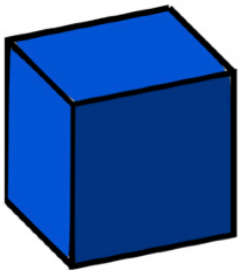

Long?_____ Wide?_____

Your choice!

Measure an object you find in the classroom and draw it below:

Draw here:

How many.....

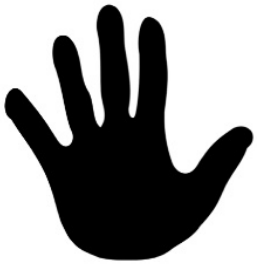

Long?_____ Wide?_____

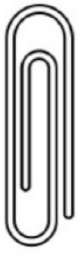

Long?_____ Wide?_____

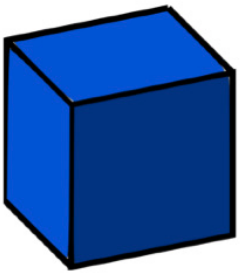

Long?_____ Wide?_____